Identify The Fraction Name _____

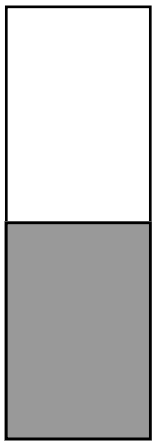

One part shaded out of 2 parts total

1/2 or $\frac{1}{2}$

One Half

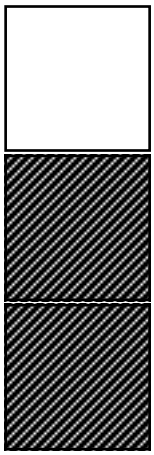

Two parts shaded out of 3 parts total

2/3 or $\frac{2}{3}$

Two Thirds

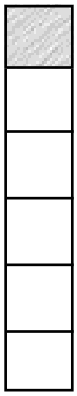

Directions: Look at the figures and write down the fraction in numbers and words.

Fraction = _____

_____

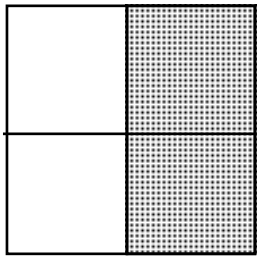

Fraction = _____

_____

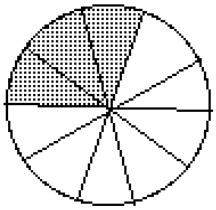

Fraction = _____

_____

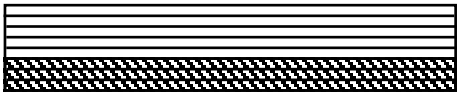

Fraction = _____

_____

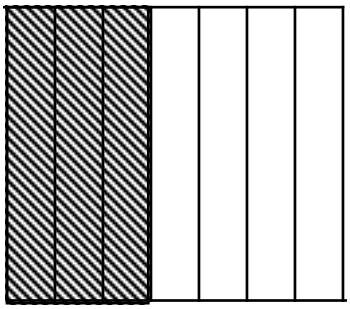

Fraction = _____

_____

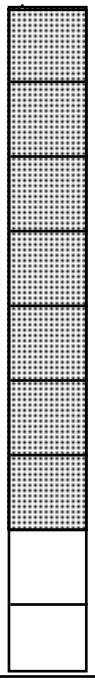

Fraction = _____

_____

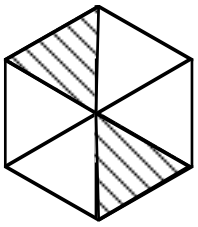

Fraction = _____

_____

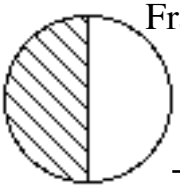

Fraction = _____

_____