NAME _____

Model and compare fractions

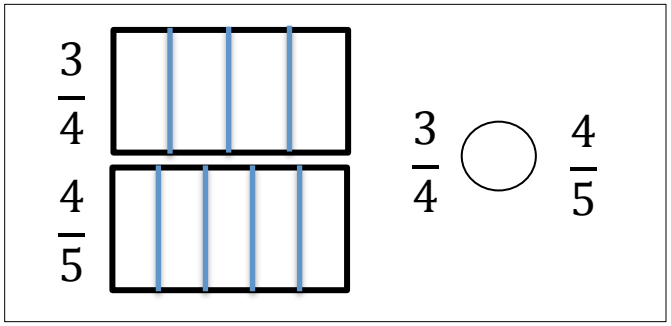

Create 8 sets of fractions to compare.

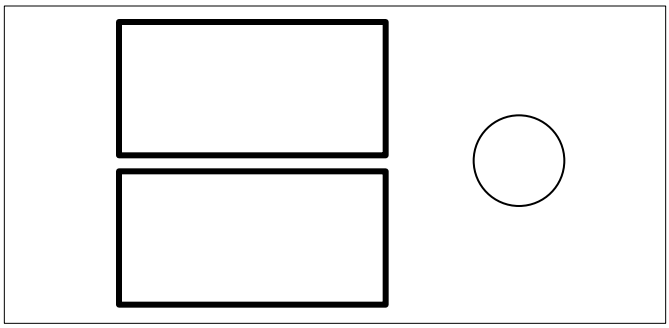

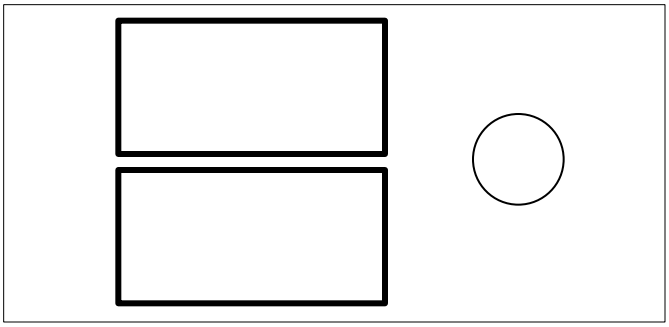

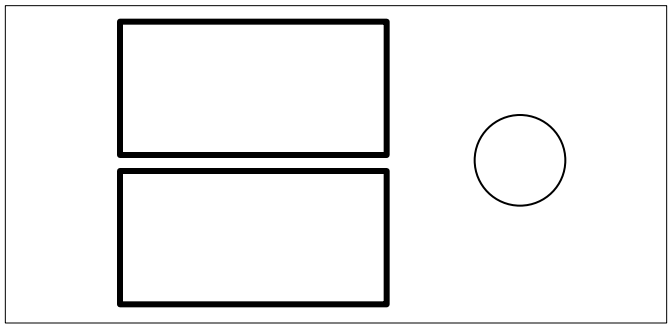

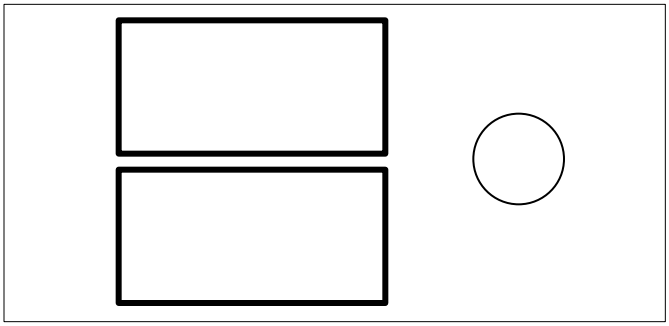

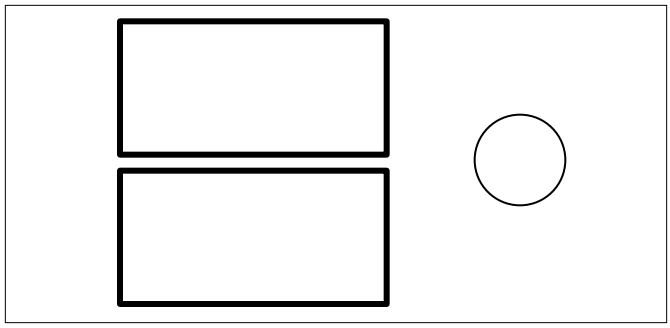

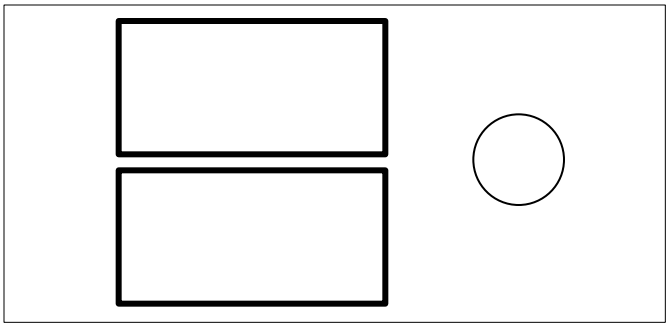

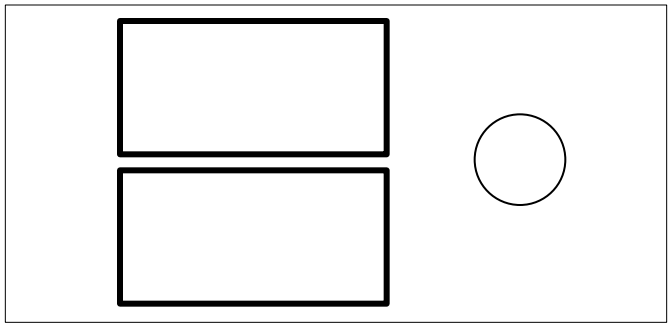

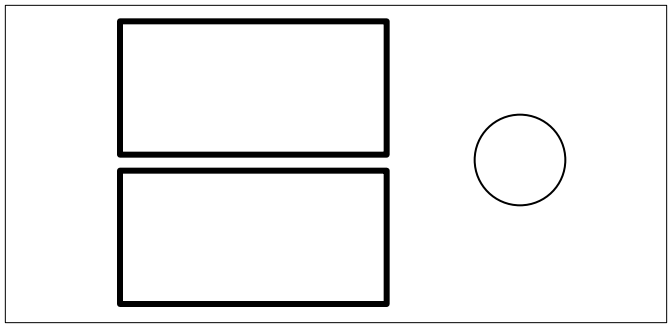